DELHI PUBLIC SCHOOL UDHAMPUR

NAME:- _____ **CLASS:- 2nd ( )**

" I heard the bells on Christmas day

Their old familiar carols play

And wild and sweet

The words repeat

Of peace on earth, Good will to men"

HAPPY NEW YEAR 2019

With this note we wish our students great vacations our only request to parents is to enjoy the winter but its too cold also, so do take care of our tiny to tots.

HAPPY WINTER VACATIONS

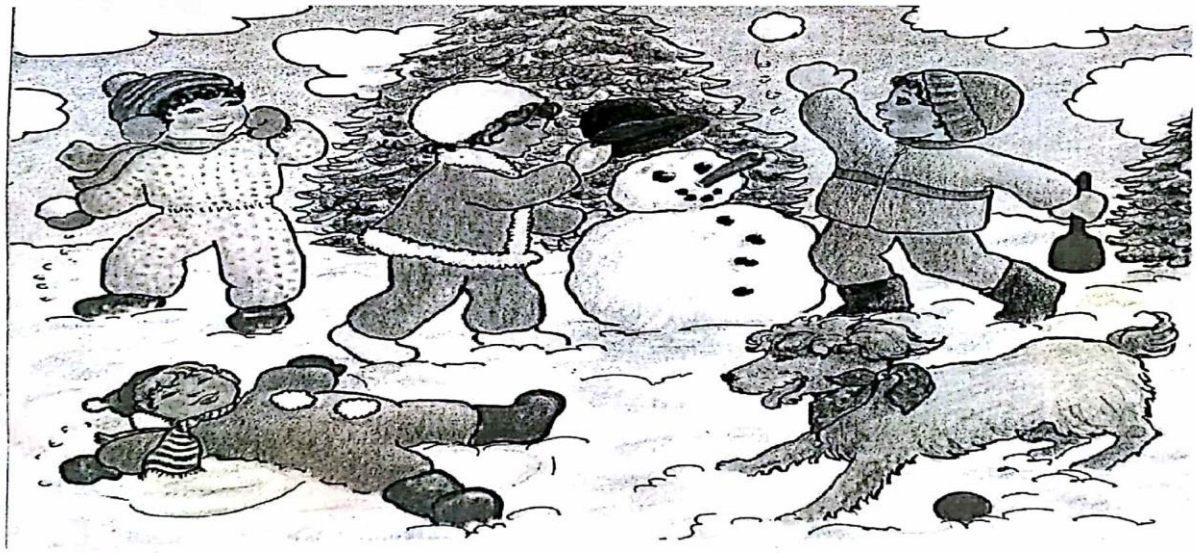

Winter holidays begin from 1st Jan, 2019. School will reopens on 16th Jan 2019

DELHI PUBLIC SCHOOL UDHAMPUR

Worksheet-1

Class: 2nd Subject: English

Homophones

I. Homophones are words that sound the same even though their meanings and spellings are different.

For example: Two – too, Sail – sale

Write a homophone for the given words.

1. Stair _____
2. Night _____
3. Read _____
4. Pane _____
5. Hare _____
6. Ate _____
7. No _____
8. Site _____
9. Write _____
10. Maid _____
11. There _____
12. Tail _____

Make sentences with the following pairs of homophones.

1. Sun:

_____

Son:

_____

2. Year:_____

_

Ear:

_____

II. Fill in the blanks using the correct word from the bracket.

1. The mother told her _____ not to play in the _____. (sun, son)
2. The teacher asked the children to _____ the answers on the _____ hand side. (write, right)
3. In the fairy _____, the dog had a curly _____. (tail, tale)
4. There are _____ little birds sitting on a tree. They are _____ young _____ fly. (two, too, to)
5. I _____ my mother would buy me a _____ dress. (knew, new)

DELHI PUBLIC SCHOOL UDHAMPUR

Worksheet – 2

Class: 2nd Subject: English

All About Elephant

The elephant is a strong animal. It has two long white teeth. They are called tusks. Th elephant also has a very long nose which is called a trunk. It has huge, fan-like ears. There help them hear sounds from very far and also to drive away flies! The mother elephant has one baby every four years. The baby weighs almost 100kg. That is big baby! An hour after its birth, the baby elephant can walk. The father elephant gathers grass or breaks a few branches for the baby to eat. The baby elephant remains close to the mother. When the babies are 11 year old, the father elephant leaves the herd. Elephants love to eat grass, leaves, bamboo shoots, bark and roots. They also like sugarcane and banana. Elephant live in families, sometimes as big as twenty members. They also communicate with each other and take care of each other. Elephants are hunted for their tusks. These gentle giants need protection. In many countries, there are special laws to protect them.

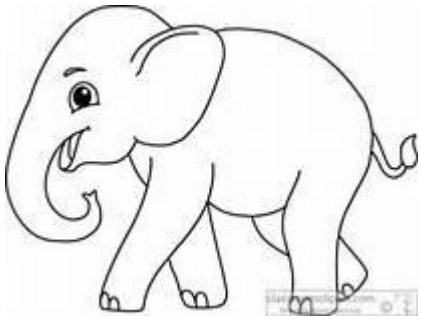

A. Name the parts of an elephant.

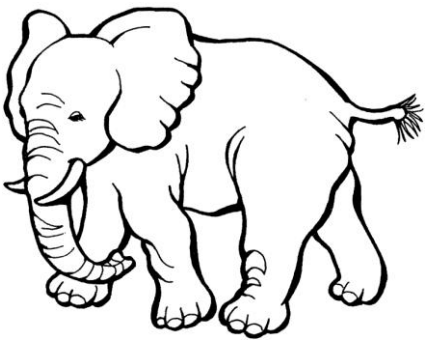

E _____ _____

T _____ _____K

T R _____ _____

B. Read the passage. Tick (✓) True or False.

C. The elephant can hear sounds from far away.

a) True ☐ b) False ☐

1. The mother elephant has one baby in a year.

a) True ☐ b) False ☐

2. The baby elephants live mostly with their mothers.

a) True ☐ b) False ☐

3. The baby elephants begin to walk an hour after they are born.

a) True ☐ b) False ☐

DELHI PUBLIC SCHOOL UDHAMPUR

Worksheet – 3

Class: 2nd Subject: English

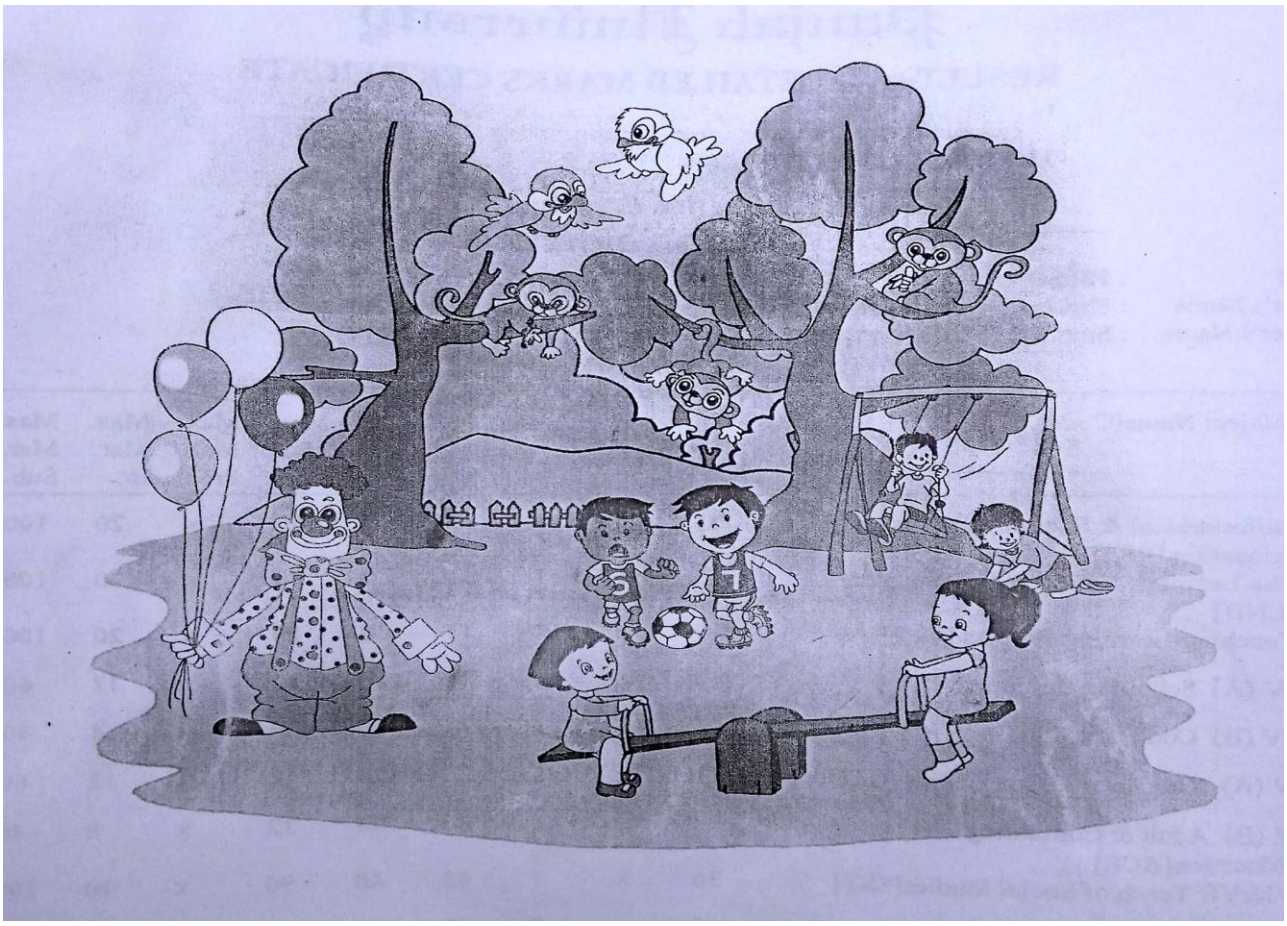

Write six sentences to describe this picture.

_____

_____

_____

_____

DELHI PUBLIC SCHOOL UDHAMPUR

Worksheet – 4

Class: 2nd Subject: English

Practice

Observe the use of the following.

in, on, under, behind, between

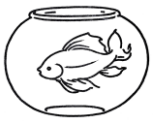

in

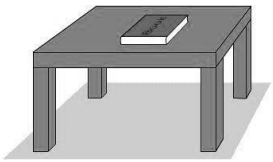

on

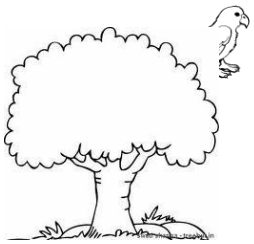

behind

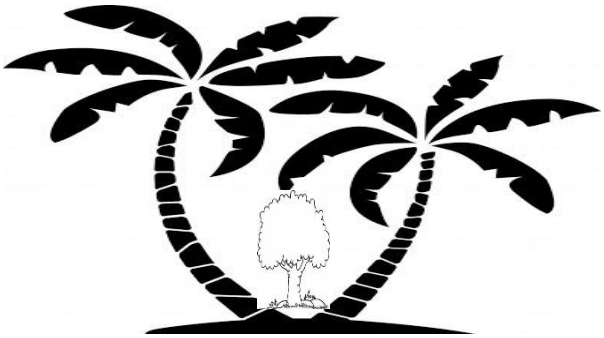

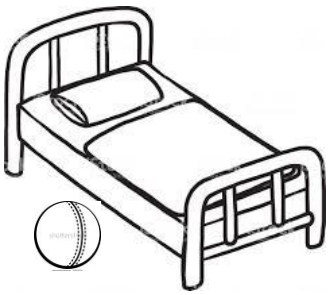

between under

Draw a cat.

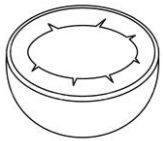

in

on

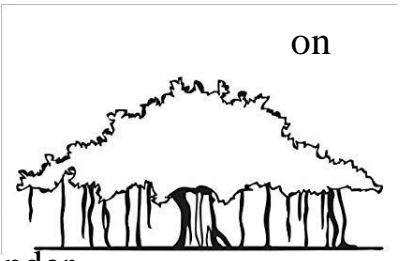

under

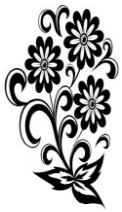

between

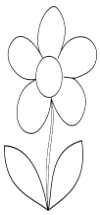

Read the sentences and draw the pictures.

1. A drum is on the chair.
2. A cat is under the table.
3. A spoon is in the dish.
4. A boy is between the two trees.
5. The sun is in the sky.
6. The fish is in the pond.

1.

2.

3.

4.

5.

6.

DELHI PUBLIC SCHOOL UDHAMPUR

कार्य पत्रिका – 1

कक्षाः दूसरी

विषयः हिन्दी

1. अंकों में लिखोः–

आठ	तेरह .....
ग्यारह.....	पाँच .....
चार	बीस .....
नौ	पंद्रह .....

2. अपनी माँ के बारे में पाँच वाक्य लिखो। उनका एक चित्र भी चिपकाओः–

- मेरी माँ का नाम _____ है।
- मेरी माँ _____ पहनती हैं।
- मेरी माँ _____ साल की हैं।
- मेरी माँ को _____ खाना अच्छा लगता है।
- मेरी माँ बहुत _____ है।

कार्य पत्रिका – 2

कक्षाः दूसरी

विषयः हिन्दी

1. उलटे अर्थ वाले शब्द मिलाओः–

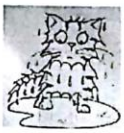

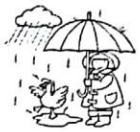

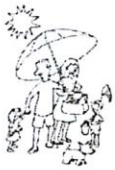

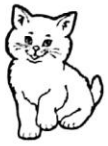

गर्मी

छोटा

गीला

दिन

कठिन

बड़ा

रात

सरल

सर्दी

सूखा

2. समान अर्थ वाले शब्द मिलाओः–

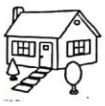

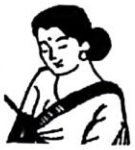

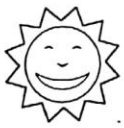

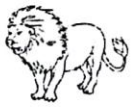

माँ

घर

शेर

पेड़

सूरज

सूर्य

वृक्ष

माता

गृह

सिंह

3. विलोम शब्द के जोड़ों में से जो गलत है उस पर घेरा लगाओः–

हँसना ≠ सोना / रोना

ऊपर ≠ नीचे / पीछे

अच्छा ≠ पूरा / बुरा

लंबा ≠ ऊँचा / छोटा

गर्म ≠ ठंडा / मीठा

नया ≠ साफ़ / पुराना

लाल काले पीला नीले हरी

कक्षाः दूसरी

कार्य पत्रिका – 4

विषयः हिन्दी

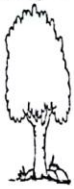

चित्रों के बारे में बताने वाले दो–दो शब्द बॉक्स से छाँटकर पहले बोलो फिर लिखो–

.....

.....

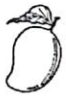

.....

.....

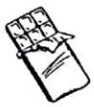

.....

.....

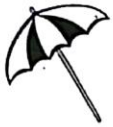

.....

.....

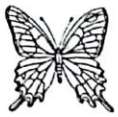

.....

.....

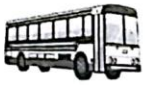

.....

.....

छोटी
हरा
मीठी
मीठा
नई
पीला
नीली
अच्छी
रंग–बिरंगी
ऊँचा
लंबी
सुंदर

लाल रंग की दो वस्तुओं के चित्र बनाओ और रंग भरोः–

सोना ≠ जागना / उठना मोटा ≠ पतला / बड़ा

कार्य पत्रिका – 3

कक्षाः दूसरी विषयः हिन्दी

सही शब्द से वाक्य पूरे करोः–

यह _____ पेंसिल किसकी है? 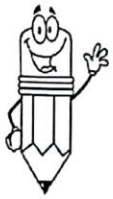

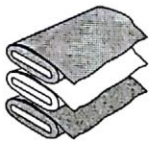

मुझे एक _____ कपड़ा चाहिए।

तोता _____ मिर्च खाता है। 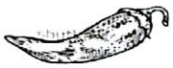

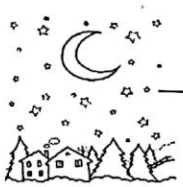

_____ आकाश में तारे चमक रहे हैं।

_____ बादल गरजने लगे। 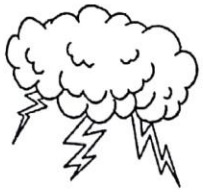

DELHI PUBLIC SCHOOL UDHAMPUR

Worksheet – 1

Class: 2nd Subject: Math

Data Handling

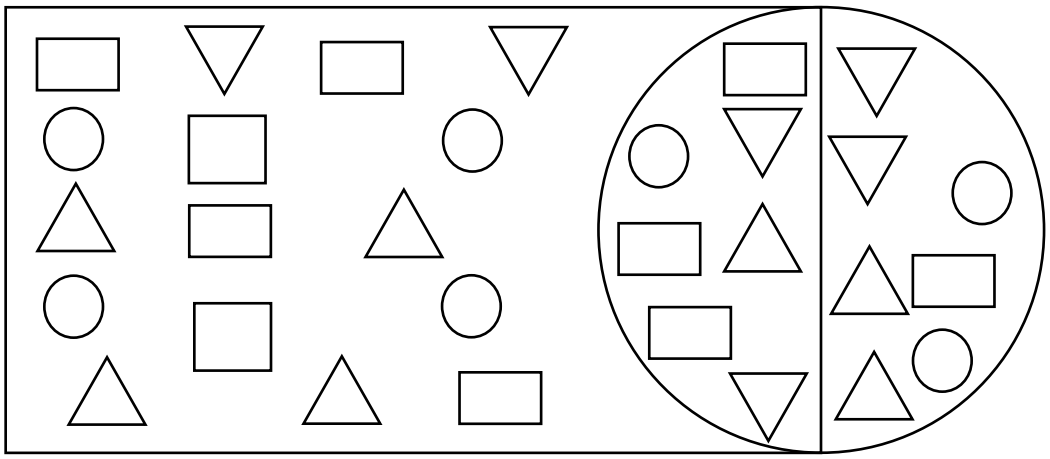

Ritika made a poster. She used it to arrange some shapes on it.

1. Colour the shapes.

2. Complete the following table.

Shape	Number of shapes
▭	
□	
△	
○	

3. Fill in the blanks:

a) There are …….. ▭ in the circle.

b) There are …….. ○ in the rectangle.

c) There are …….. △ in the circle.

d) Number of ▭ in the circle is ……..(more/less) than

the number of ▭ in the rectangle.

e) Total number of shapes in the circle is ……

f) Total number of shapes in the rectangle is ……

g) Total number of shapes on the poster is ……

h) Colour the shape which is not in the circle.

▭ ○ □ △

4. Arrange the shapes used on the poster in descending order.

Shape	Number

DELHI PUBLIC SCHOOL UDHAMPUR

Worksheet – 2

Class: 2nd Subject: Math

Q1.

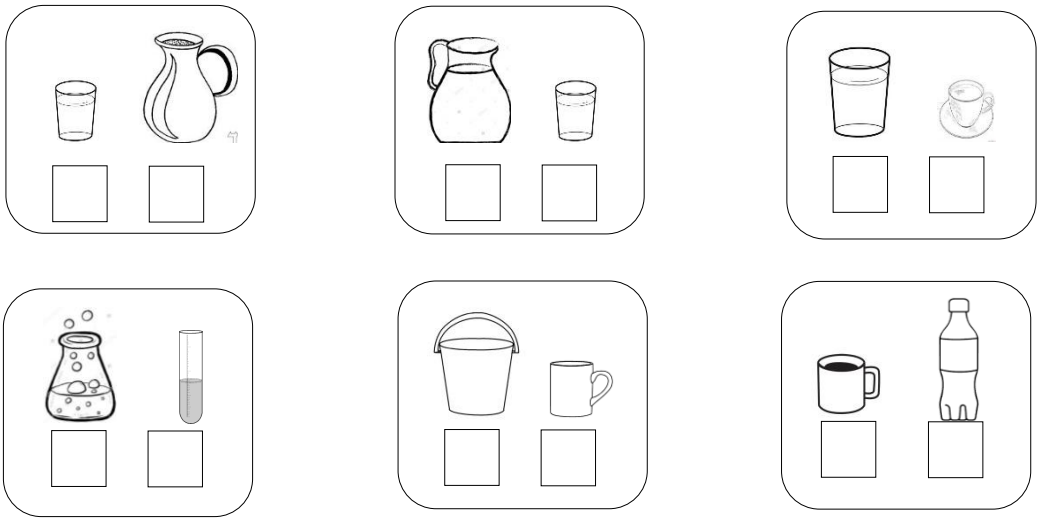

Tick (✓) the container having more capacity:

Q2. Circle the correct answer:

a) A bottle of milk 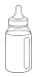 2L 2ml

b) A tank of water 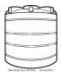 500L 500ml

c) A syrup bottle 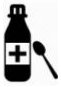 60L 60ml

d) A spoon of honey 5L 5ml

e) An aquarium 50L 50ml

f) A shampoo bottle 350L 350ml

g) A cup of coffee 100L 100ml

Q3. How many can you fill? Tick mark:

1. 300mL 100mL disposable cups

2. 60mL 10mL droppers

3. 10L 2 L mugs

4. 50L 10 L buckets

Q4. Convert into milliliter:

7 L = 7000 mL ☐ *3 L =* ☐ *mL*

9 L = ☐ *mL* *6 L =* ☐ *mL*

Q5.

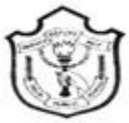

Convert into litre:

☐ ☐

5000 mL = L

4000 mL = L

8000 mL = ☐ L

1000 ☐

DELHI PUBLIC SCHOOL UDHAMPUR

Worksheet – 3

Class: 2nd

Subject: Math

A. Tick [✓] the correct option.

1. The Sun rises in the morning / evening.
2. There are 12 / 24 hours in a day.
3. The time after mid day is called evening / afternoon.
4. There are 60 / 3600 seconds in one minute.

B. Answer the following:

1. How many days are there in a week?

_____

2. What is a leap year?

_____

3. How do we know the time?

_____

C. Unscramble the letters to make names of the months in a year.

1. CAMRH _____
   (This month comes before April)
2. YRAJNUA _____
   (First month of the year)
3. YEFRBURA _____
   (This month has minimum number of day)
4. RDBMCEEE _____
   (Christmas is celebrated in this month)
5. RBOOCTE _____
   (Gandhiji's birthday is celebrated in this month)

D. Fill in the blanks.

1. Monday comes between _____ and

   _____

2. Wednesday is followed by _____.

3. Friday comes before _____.

4. Thursday comes after _____.

E. Show the given timings on the clocks by draying both minute and hour hands.

4.30

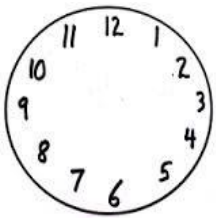

1.00

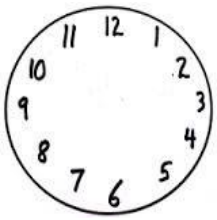

6.00

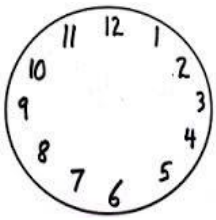

3.45

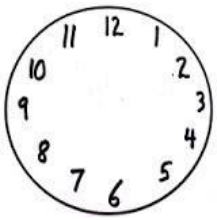

F. Draw a clock. Write numbers on its dial. Show the time on which you get up in the morning everyday.

Worksheet – 4

Class: 2nd Subject: Math

Q1. Alia and her friends went to a shop to buy fruits.

1. Colour the fruits.

Apples

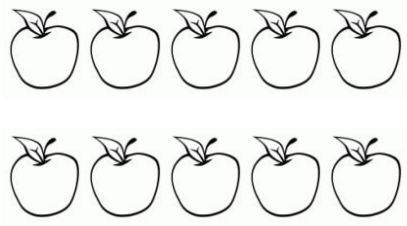

Pineapples

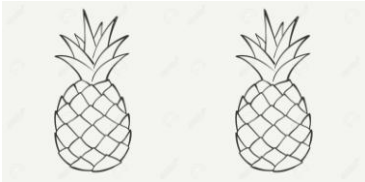

Banana

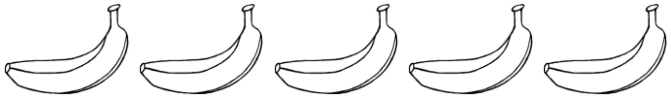

Mangoes

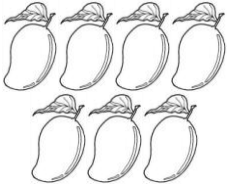

Oranges

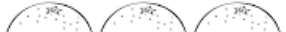

Pomegranates

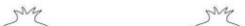

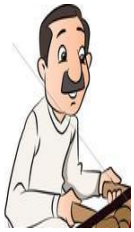

2. Complete the following table:

Fruit	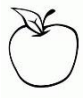	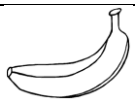	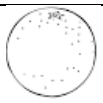	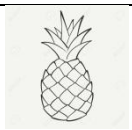	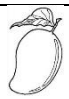	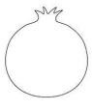
Number						

3. Which fruit is available the most? _____

4. Which fruit is available the least? _____

Q2. With the help of your scale measure the length of the following objects.

a) Crayon _____cm b) Sharpner _____cm

c) Pencil _____cm d) School diary _____cm

Q3. Write the unit of length (m or cm) that is used to measure these objects:

a) Length of a blackboard. _____

b) Length of teacher's table _____

c) Length of a chalk _____

d) Length of your notebook _____

e) Length of your skipping rope _____

f) Length of your lunch box _____

g) Length of your school bus_____

h) Length of your shoes _____

Q4. Write in centimeters:

4 m = _____cm 7 m = _____cm 8m = _____cm

3 m = _____cm 1 m = _____cm 2 m = _____cm

Q5. Write in metre 100 cm = _____m 400 cm = _____m

700 cm = _____m

300 cm = _____m 500 cm = _____m 600 cm = _____m

DELHI PUBLIC SCHOOL UDHAMPUR

Worksheet – 1

Class: 2nd Subject: EVS

Q1. Fill in the blanks.

1. The upper part of the mountains are covered with _____.
2. A big channel of flowing water is called _____.
3. Sandy lands are called _____.
4. A map is draw on a piece of _____.
5. Use _____ to locate places in our neighbourhood.

(Paper, Snow, Deserts, Directions, Rivers)

Q2. Unscramble the words.

1. D _____R_____C_____I_____N_____.
2. E_____S_____.
3. NVR_____H.
4. A_____T_____M_____.
5. S_____R_____N_____.
6. SC_____ _____T_____R.

Q3. Match the following?

Flat Ground	*Silk Worm*
High Land	Cotton Plant
Sandy Land	Compressed Natural Gas
Cotton	Plain
CNG	Deserts

Silk Hills

Q4. Circle the odd in each group.

1.	Car	Bus	Scooter	Bicycle
2.	Mules	Ponies	Camel	Bus
3.	Nylon	Rayon	Jute	Terylene
4.	Weaver	Washerman	Tailor	Silk worm

DELHI PUBLIC SCHOOL UDHAMPUR

Worksheet – 2

Class: 2nd Subject: EVS

A. Tick (✓) the correct options.

1. We get wool from

a) A plant b) Sheep c) Silk worm

2. Cotton clothes keep us

a) Warm b) Dry c) Cool

3. Who stitches clothes?

a) Draper b) Dyer c) Tailor

4. Sweaters are worn in

a) Summers b) Winters c) Monsoons

B. Write 'True' or 'False'.

1. We use raincoat to keep our bodies dry.
2. Silk cloth is very hard.
3. Thread is woven into cloth.
4. Children wear uniforms at school.
5. All clothes are not made of fibres.

C. Draw any two dresses.

Worn in Summers		Worn in Winters	

D. Think and answer.

1. Does the sheep feel pain when hair are removed from its body?

   _____

2. How do raincoats help in keeping us dry?

   _____

3.

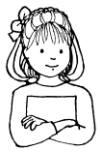

Help Neha to decide which dress she has to wear on which time of the day. Match and tell.

1. Neha has to go to school. (a) 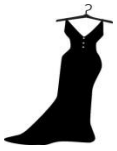

2. Neha has to go to wedding. (b) 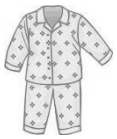

3. Neha has to go to bed. (c) 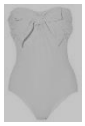

4. Neha has to go for swimming. (d) 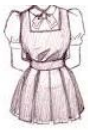

E. Answer the following.

1. Name any two natural and two man made fibres.

   _____

2. What is silk thread used for?

   _____

3. What do we do with the hair of sheep?

   _____

DELHI PUBLIC SCHOOL UDHAMPUR

Worksheet – 3

Class: 2nd Subject: EVS

Q1.

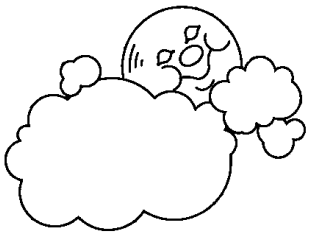

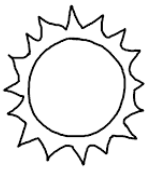

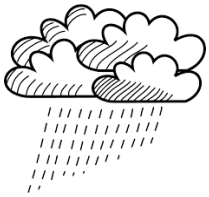

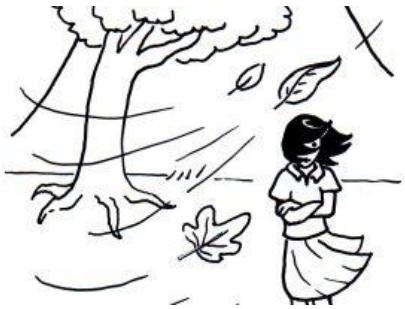

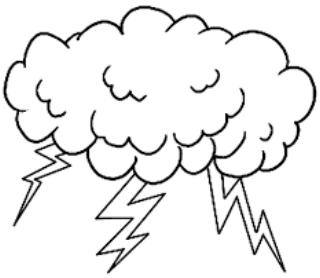

Write the correct words under each picture. Use the word box.

Sunny day	Cloudy Day	Rainy Day
Thunderstorm	Windy day	

Cloudy Day _____ _____

_____

_____ _____

Q2. Draw and colour the picture of a day you like the best.

Q3. Circle what is wrong in these pictures. Name the season and colour the pictures.

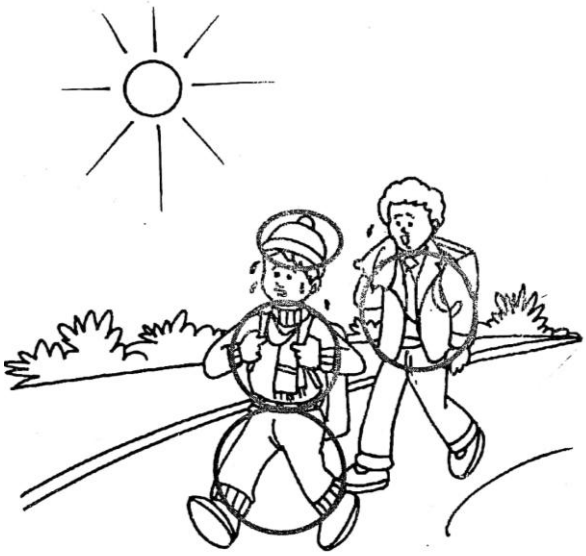

Summer

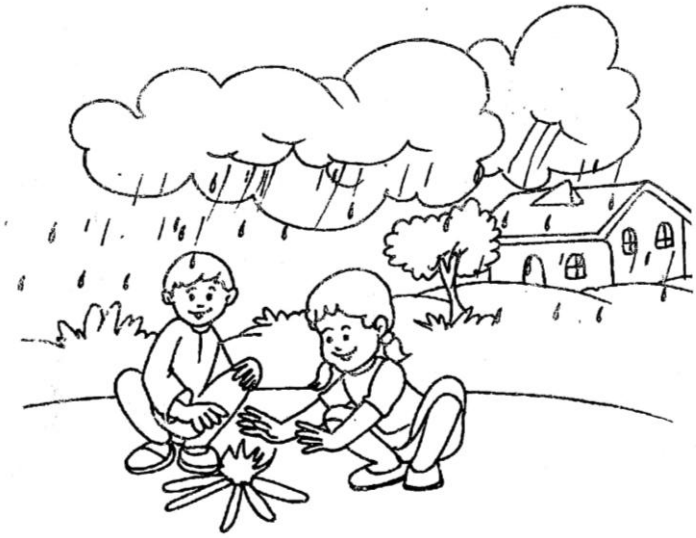

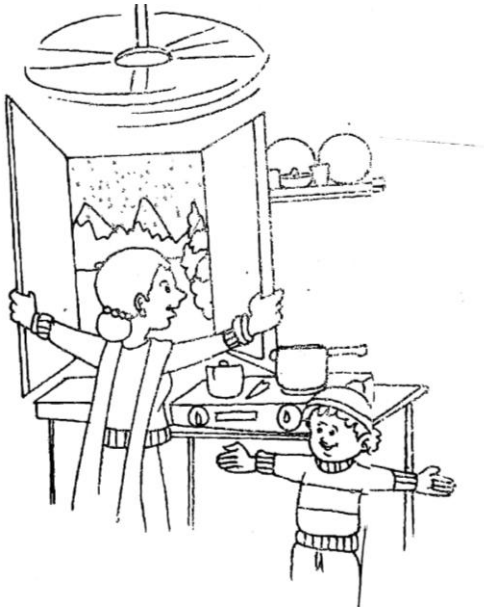

_____ _____

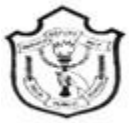

DELHI PUBLIC SCHOOL UDHAMPUR

Worksheet – 4

Class: 2nd Subject: EVS

Quiz Time

Fill in the blanks to find out the material used to make the things in the pictures and complete the crossword.

Down

1. w ___ ___l 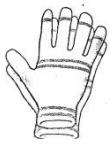

3. r___ ___ ___ ___r 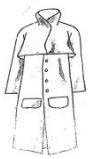

Across

2. c___t___ ___ ___ 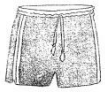

4. l___a___ ___ ___ ___ 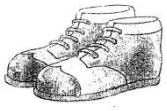

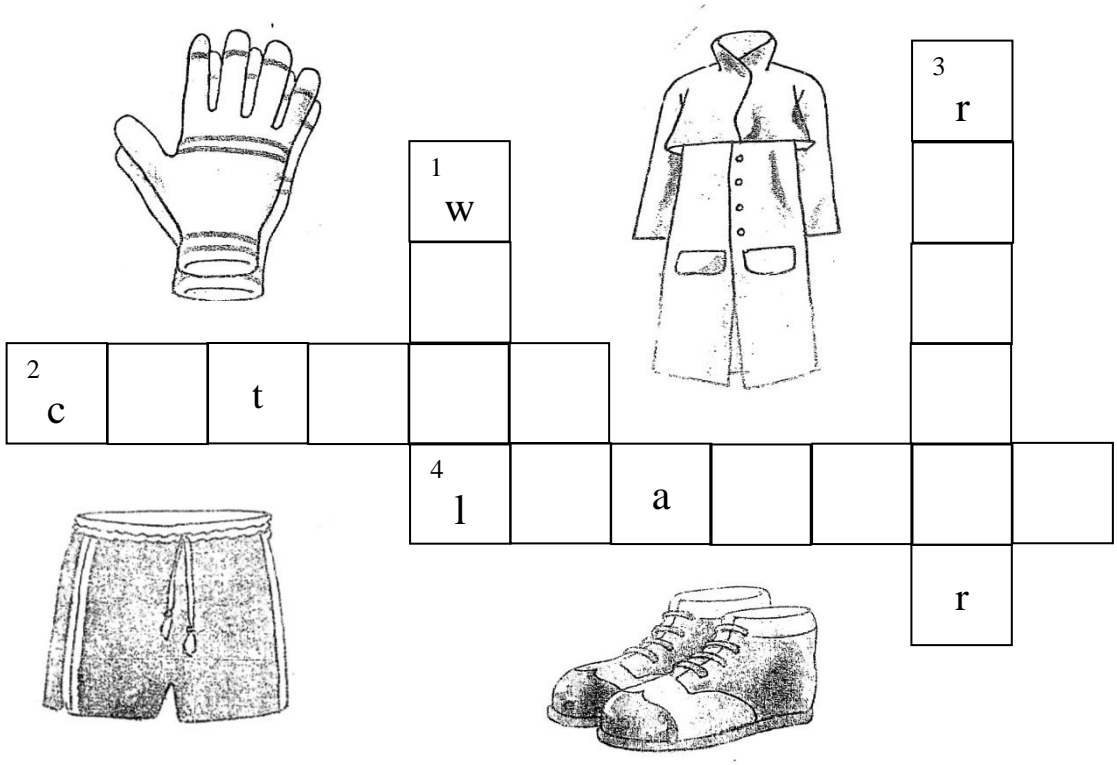

People in different countries wear different kinds of clothes.

Colour the different costumes.

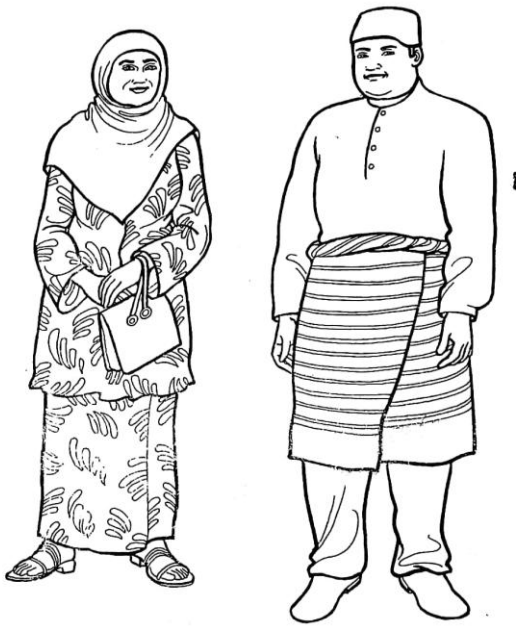

Baju Kurung and Babu Melayu from Malaysia

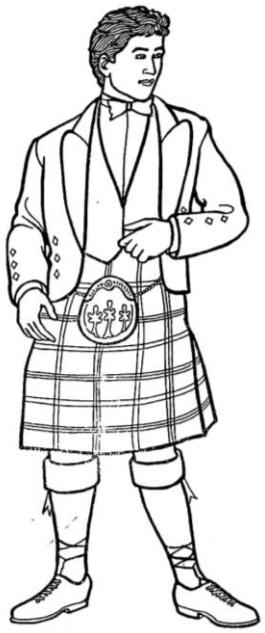

Kilt from Scotland

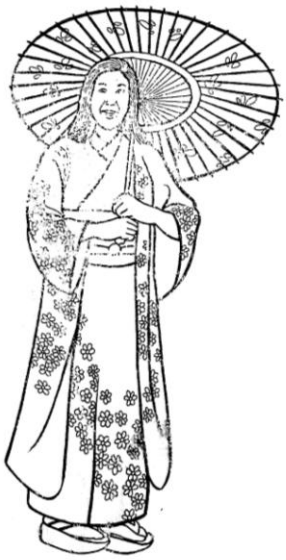

Kimono from Japan

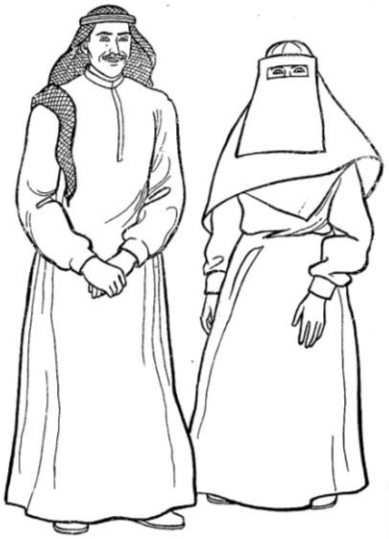

Thobe and Abaya from Saudi Arabia

DELHI PUBLIC SCHOOL, UDHAMPUR

REVISION WORKSHEET: COMPUTER

NAME:_____ **DATE:_____**

CLASS: 2( ) **ROLL NO.:_____**

Q:1.Answer the following:

Scroll bar which moves the text left or right

Bar that contains the names of the current document

Shortcut key of new document

Scroll bar which is present to the right of the document

DELHI PUBLIC SCHOOL, UDHAMPUR

REVISION WORKSHEET: COMPUTER

NAME:_____ **DATE:_____**

CLASS: 2( ) **ROLL NO.:_____**

Q:1.Answer the following:

1.Control bar is present at _____

2.To quit the current activity and

returns to the main menu _____

3.Key combination used to toggle

full screen mode in Gcompris _____

4.Main screen of Gcompris

consists of how many bars _____

5.Key combination used to hide

the control bar. _____

6. The complex star around the

activity means it is designed for age group _____

DELHI PUBLIC SCHOOL, UDHAMPUR

REVISION WORKSHEET: COMPUTER

NAME:_____ **DATE:_____**

CLASS: 2( ) **ROLL NO.:_____**

Q:1. Answer the following:

1. **What is a title bar?**

Ans:_____

_____

2.What are the two parts of the Gcompris main screen?

Ans:_____

_____

3.Give the shortcut keys of the following:

a) Redo _____

b) Open _____

c) Bold _____

d) Italic _____

e)Undo _____